Tell the Time: Writing the Time

I can correctly tell the time to the half-hour. (ACMMG020)

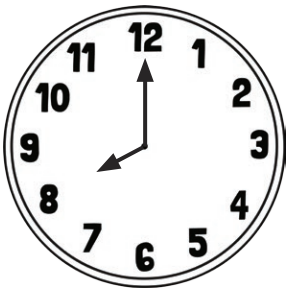

Write the time shown on each clock.

:

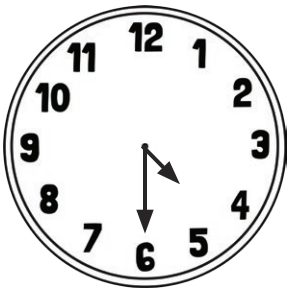

:

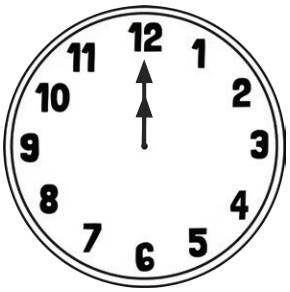

:

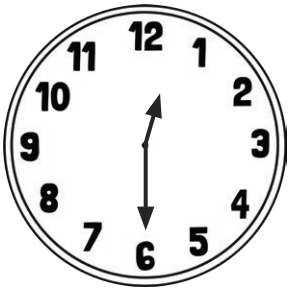

:

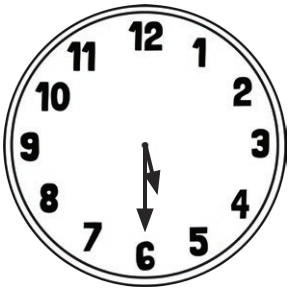

:

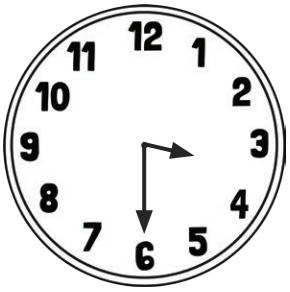

:

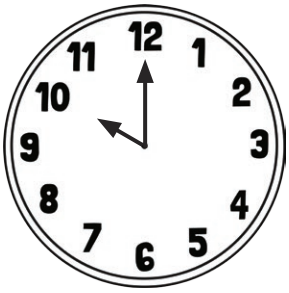

:

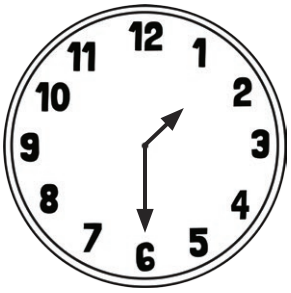

:

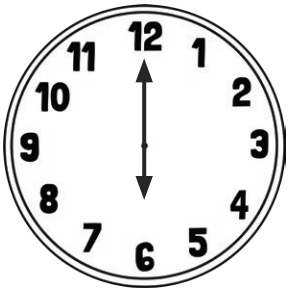

:

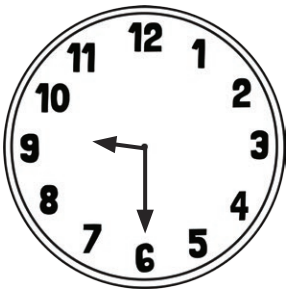

:

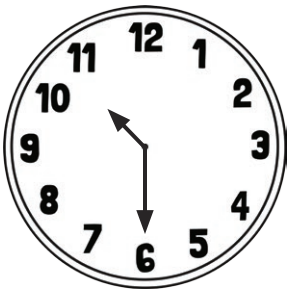

:

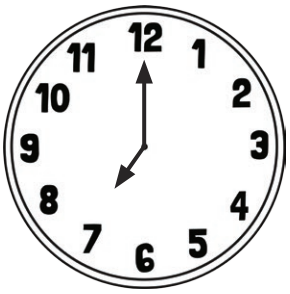

:

visit twinkl.com

Tell the Time: Drawing the Time

Draw the time shown below each clock.

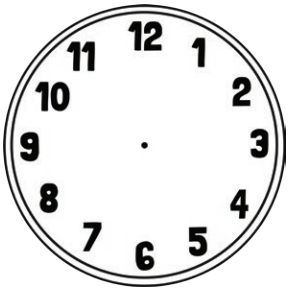

3 o'clock

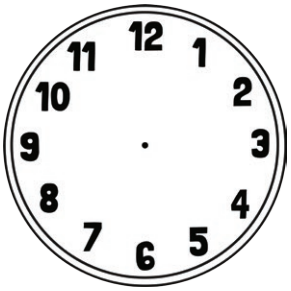

12:30

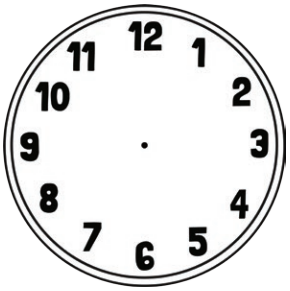

9 o'clock

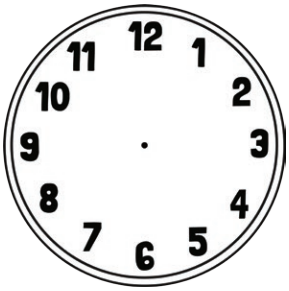

10:00

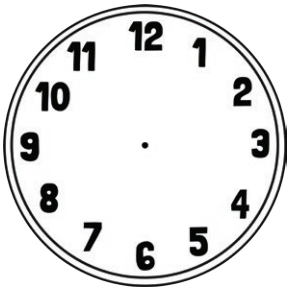

half past 3

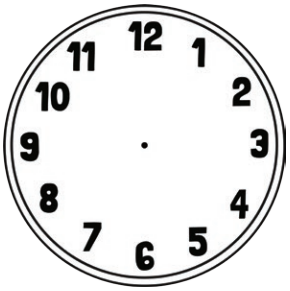

12:30

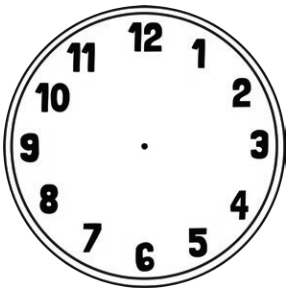

1 o'clock

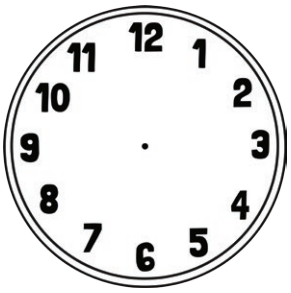

10:30

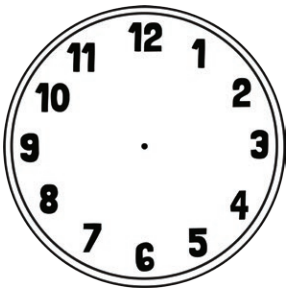

4 o'clock

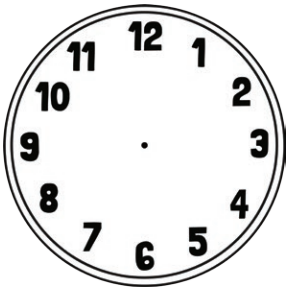

9:30

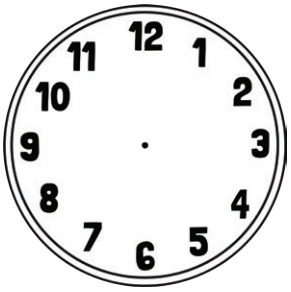

half past 7

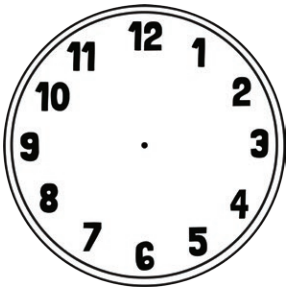

10:00

visit twinkl.com

Writing the Time **Answers**

Write the time shown on each clock.

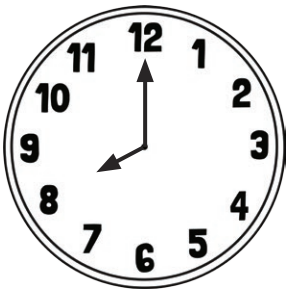

8:00

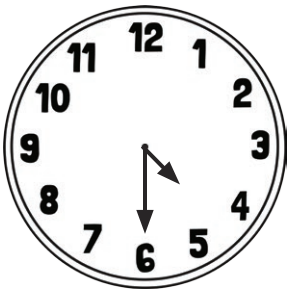

4:30

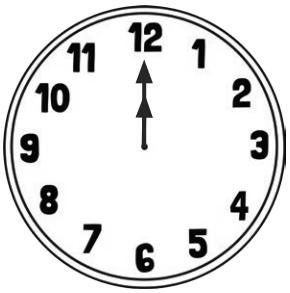

12:00

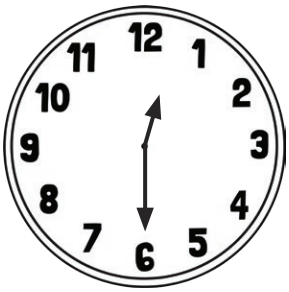

12:30

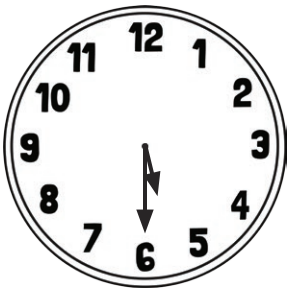

5:30

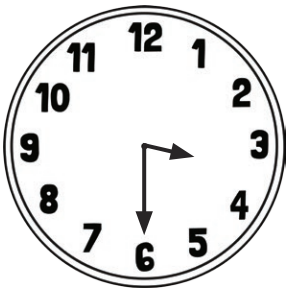

3:30

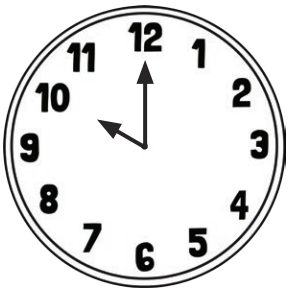

10:00

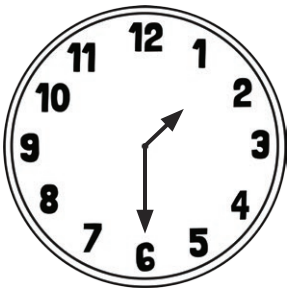

1:30

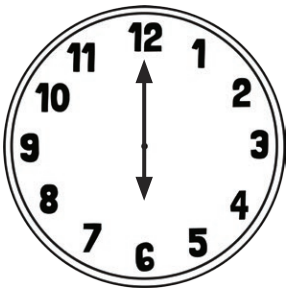

6:00

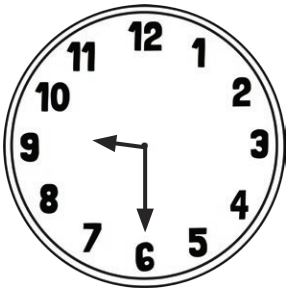

9:30

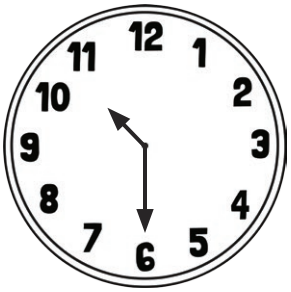

10:30

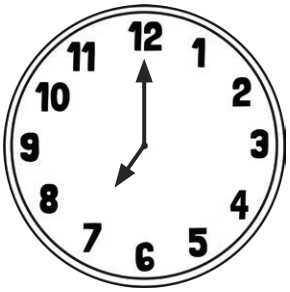

7:00

Drawing the Time **Answers**

Draw the time shown below each clock.

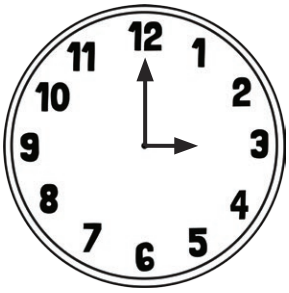

3 o'clock

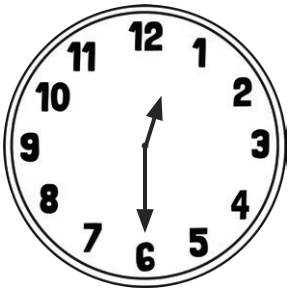

12:30

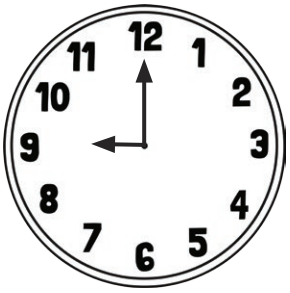

9 o'clock

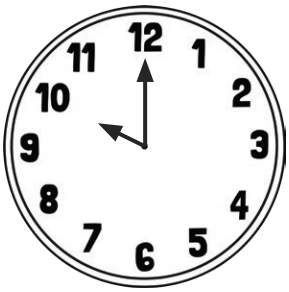

10:00

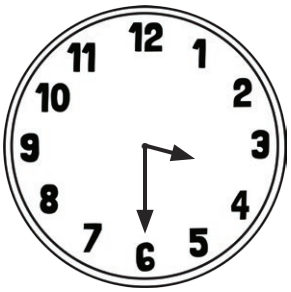

half past 3

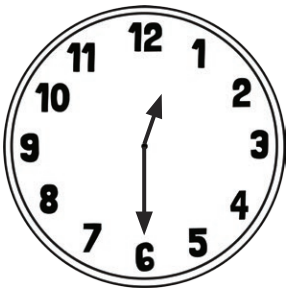

12:30

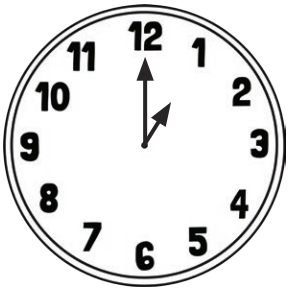

1 o'clock

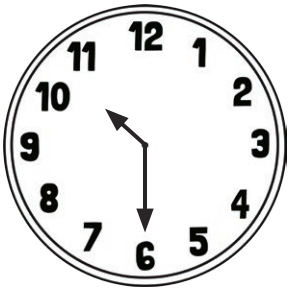

10:30

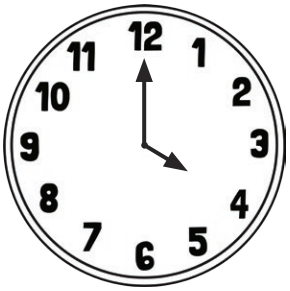

4 o'clock

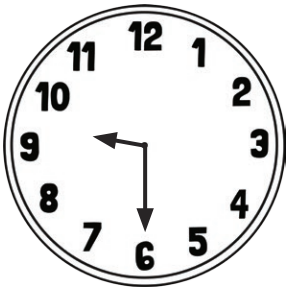

9:30

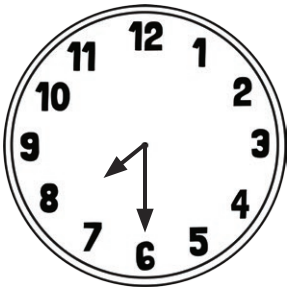

half past 7

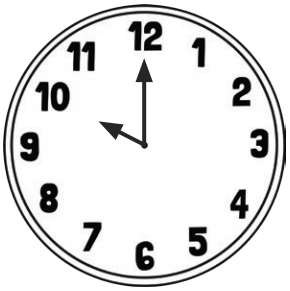

10:00