Name _____ Date _____

Capacity

Capacity is the amount a container will hold.

1.

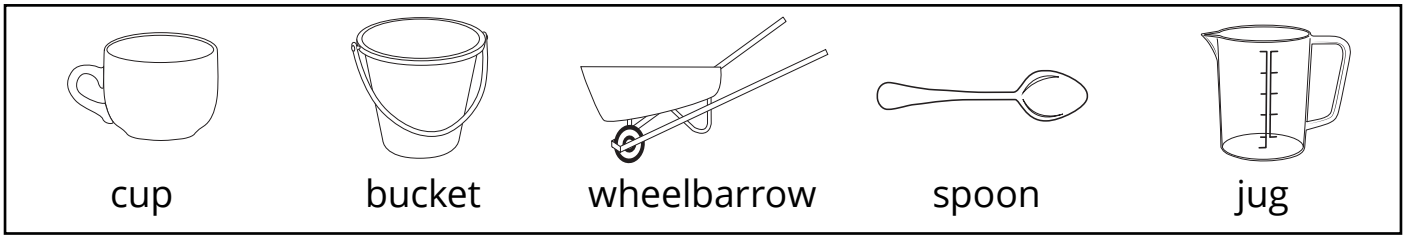

Circle the object below with the smallest capacity.

2.

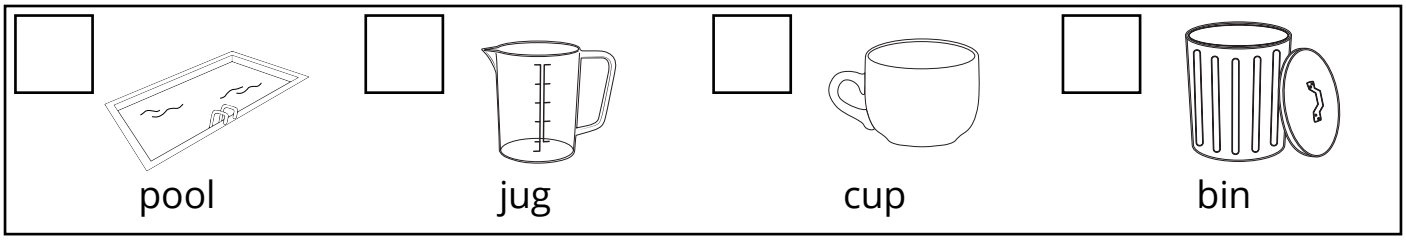

Number the objects below in descending order. Write a 1 beside the object with the largest capacity, through to a 4 for the smallest capacity.

3.

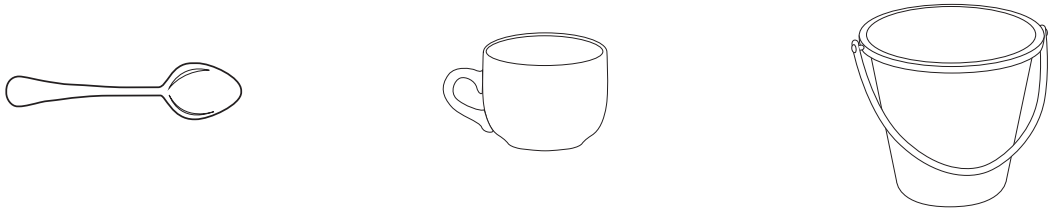

Circle the best object to fill a jug with water. Explain why.

_____

_____

4.

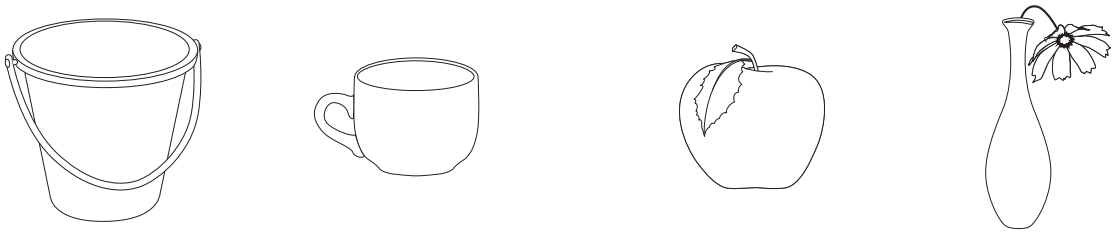

Circle the object below that would hold 0 cups of water.

teachstarter

Answers

Capacity is the amount a container will hold.

1.

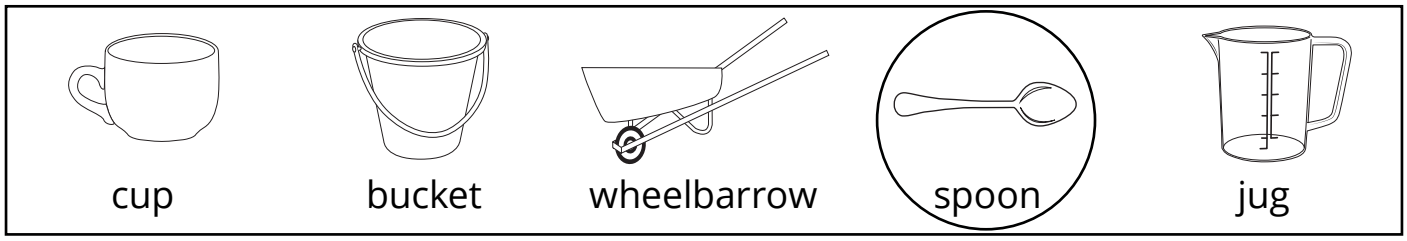

Circle the object below with the smallest capacity.

2.

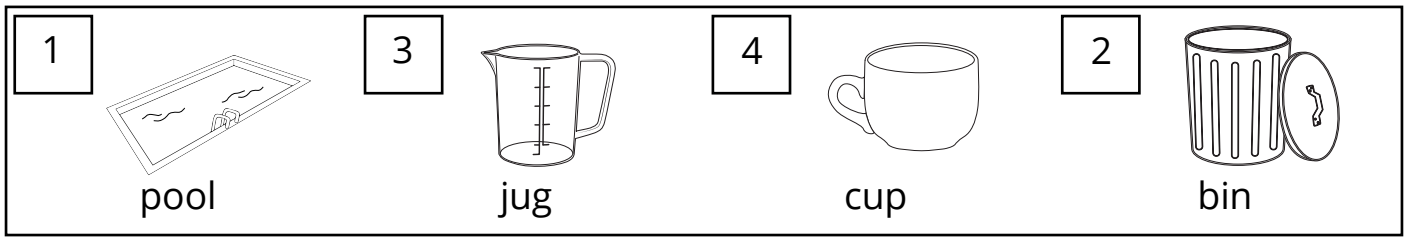

Number the objects below in descending order. Write a 1 beside the object with the largest capacity, through to a 4 for the smallest capacity.

3.

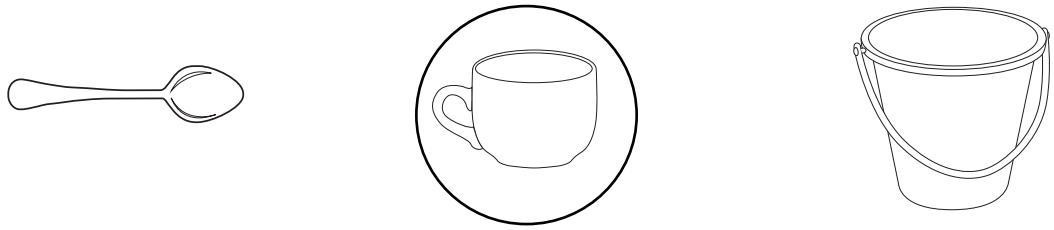

Circle the best object to fill a jug with water. Explain why.

4.

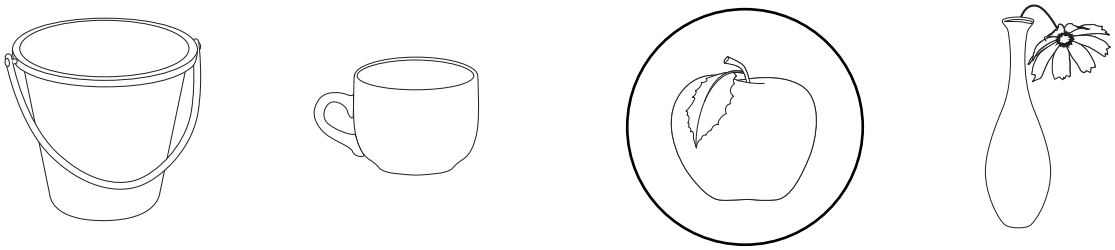

Circle the object below that would hold 0 cups of water.

teachstarter