Capacity

Can you draw a line on each container to show the water level?

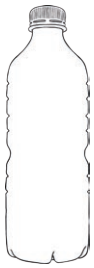

half full

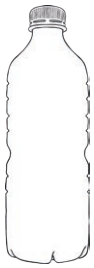

nearly full

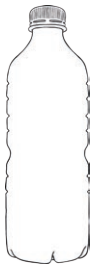

nearly empty

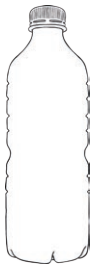

full

Which container can hold less? **Circle one.**

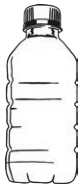

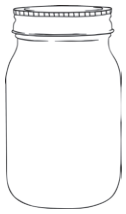

Which container can hold more? **Circle one.**

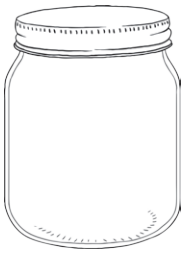

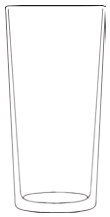

Which container can hold most? **Circle one.**

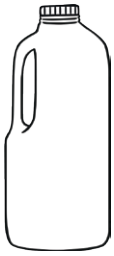

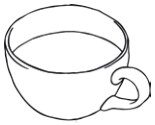

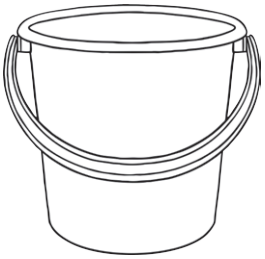

Which container can hold least? **Circle one.**

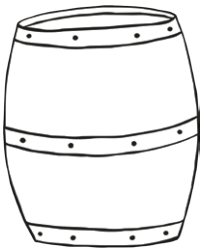

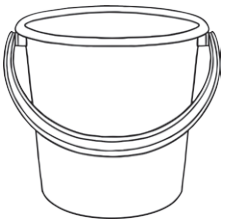

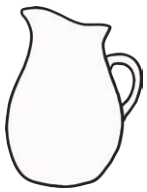

Capacity
Answers

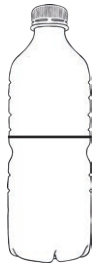

half full

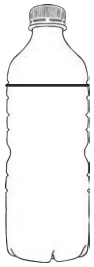

nearly full

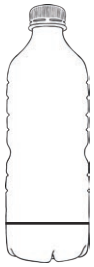

nearly empty

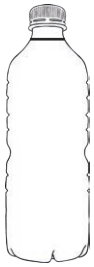

full

Which container can hold less? **Circle one.**

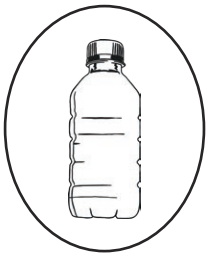

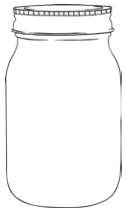

Which container can hold more? **Circle one.**

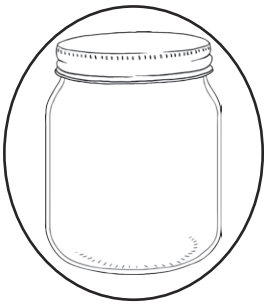

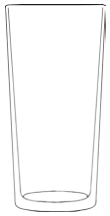

Which container can hold most? **Circle one.**

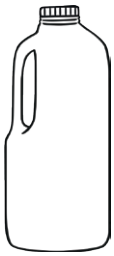

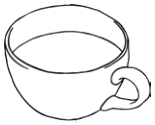

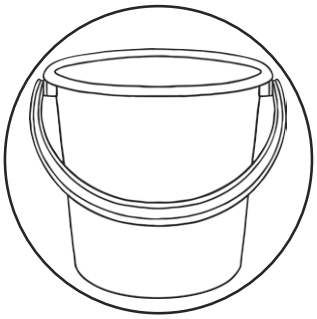

Which container can hold least? **Circle one.**

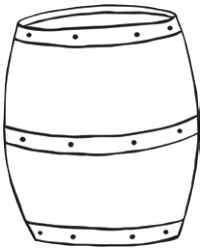

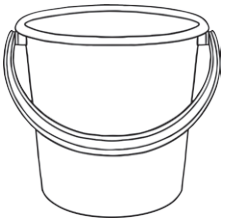

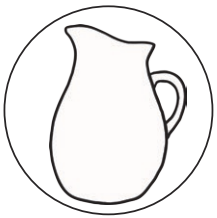