Name the 2D Shape

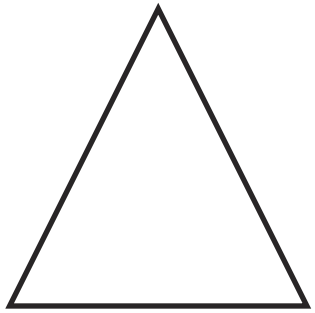

Number of sides _____

Name _____

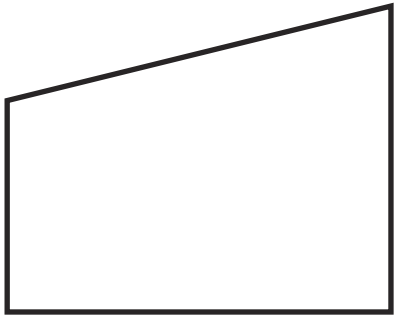

Number of sides _____

Name _____

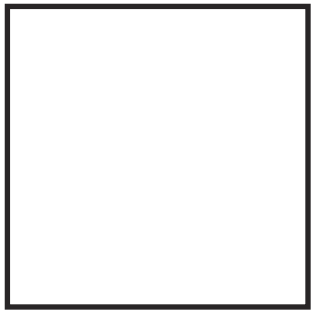

Number of sides _____

Name _____

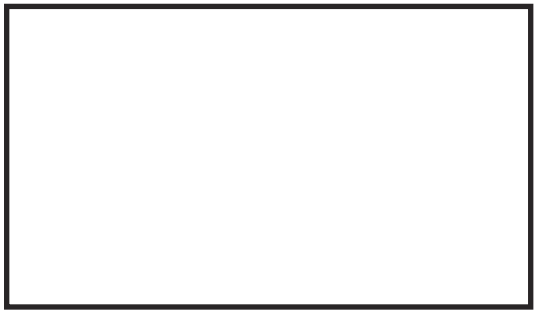

Number of sides _____

Name _____

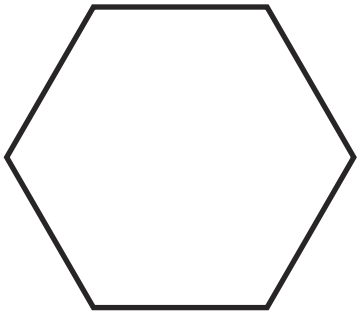

Number of sides _____

Name _____

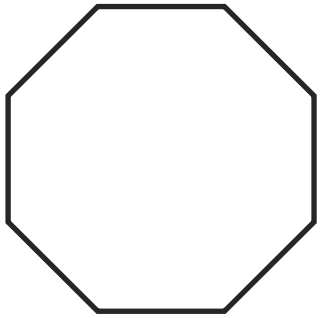

Number of sides _____

Name _____

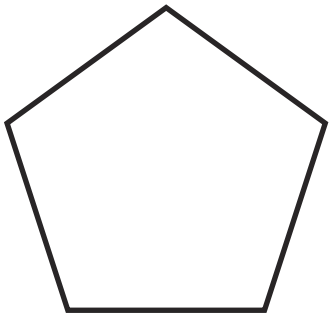

Number of sides _____

Name _____

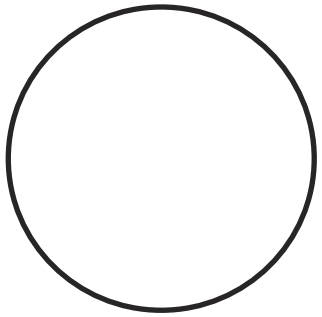

Number of curved sides ___

Name _____

Name the 2D Shape **Answers**

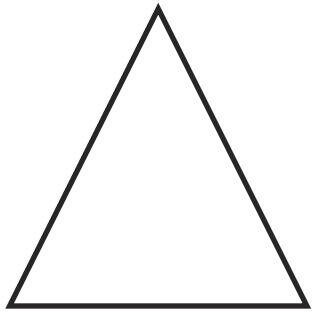

Number of sides **3**

Name **triangle**

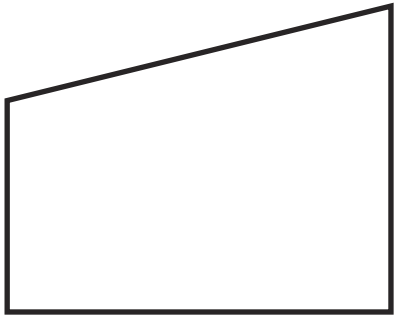

Number of sides **4**

Name **quadrilateral**

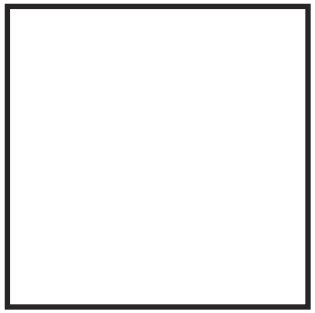

Number of sides **4**

Name **square**

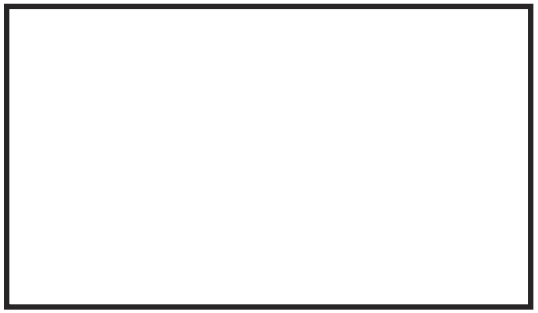

Number of sides **4**

Name **rectangle**

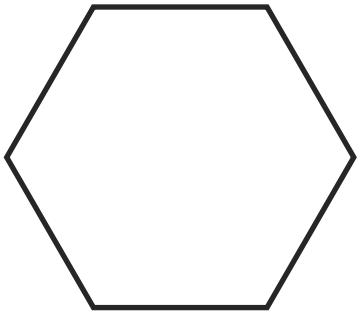

Number of sides **6**

Name **hexagon**

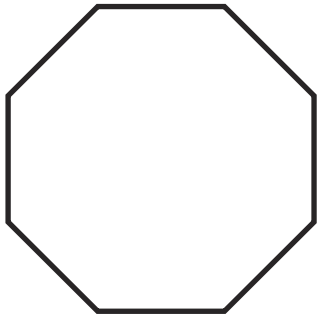

Number of sides **8**

Name **octagon**

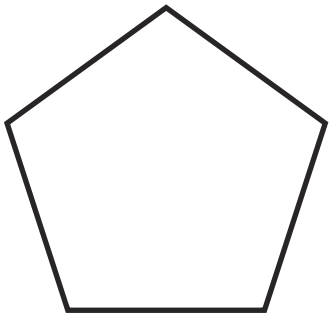

Number of sides **5**

Name **pentagon**

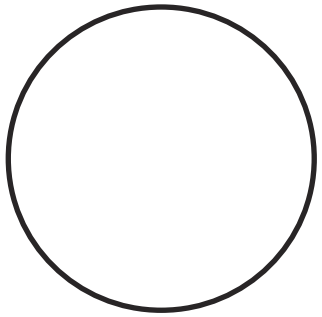

Number of curved sides **1**

Name **circle**