Think Boards Yr 2 W5

Warm Up

Fill in the blanks:

4, 6, 8, ___, 12, 14, ___, 18, 20

25, 30, 35, ___, 45, 50,___, 60 ___

45, 55, ___, 75, ___, 95, 105, ____

18, 16, 14, ___, 10, ___, 6, 4,___

25, 27, 29, 31,___, 35, ___, 39

Complete the following:

6 + 5 =___

7 + 4 =___

3 + 9 =___

4 + 5 =___

9 + 6 =___

I Do

We Are Learning To: Use think boards to solve problems.

What I'm Looking For: Filling in all four sections when solving problems.

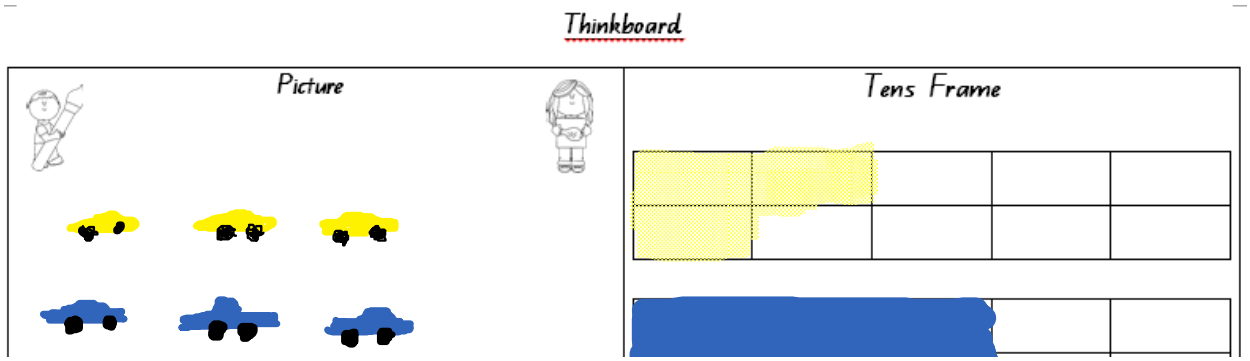

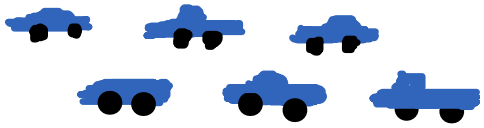

Michael saw 3 yellow cars and 6 blue cars. How many cars did he see altogether?

Number Sentence

3 + 6 = 9

Part-Part Whole

3	6
9	

We Do

In this activity, you may ask assistance from your parents so you can do it together.

You went to the shop and bought 10 red balloons for your birthday. On your way home, 3 balloons popped. How many balloons did you have left for your birthday?

Thinkboard

Picture

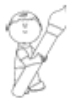

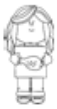

Tens Frame

Number Sentence

Part-Part Whole

You Do

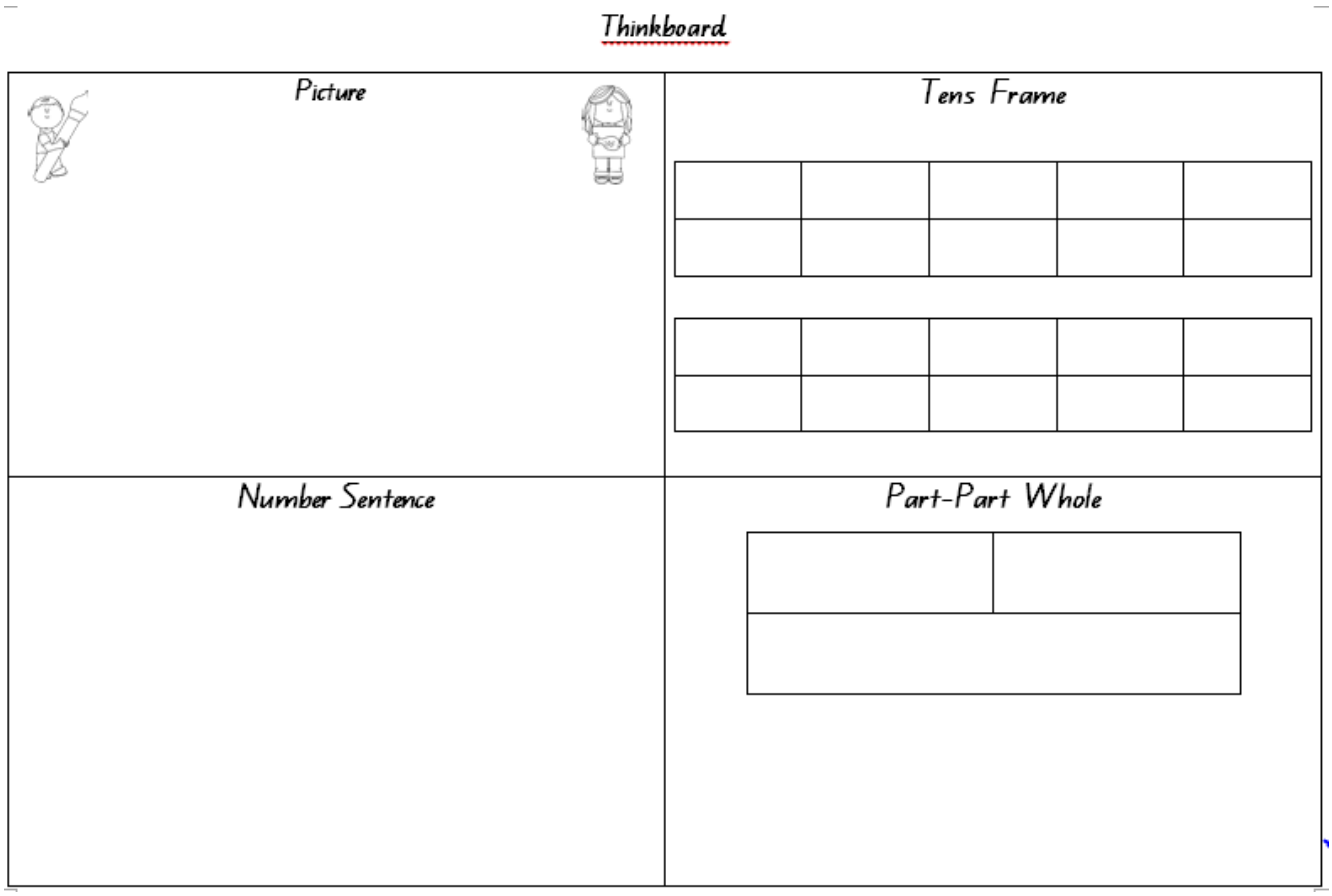

Michelle made 8 poppies and David made 6 poppies for ANZAC Day. How many poppies did they make altogether?

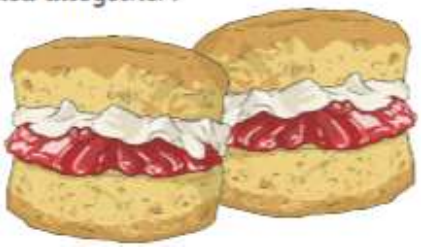

Challenge Question:

Rebecca was baking scones for her grandmothers bowling club morning tea. On Sunday morning she baked 12 scones and on Sunday afternoon she baked 6 scones. On Monday she baked 12 scones.

How many scones had she baked altogether?

Plough Back

Today, we learned to use think boards to solve problems and filled all four sections when solving problems. The four sections are: picture, ten frames, number sentence and part-part whole.