Tell the Time: Writing the Time

Write the time...

1 hour before

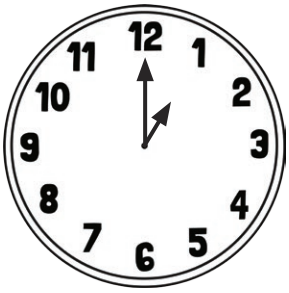

1 hour after

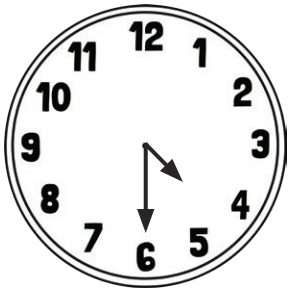

3 hours before

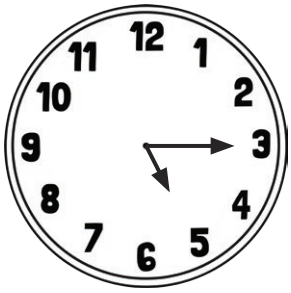

4 hours after

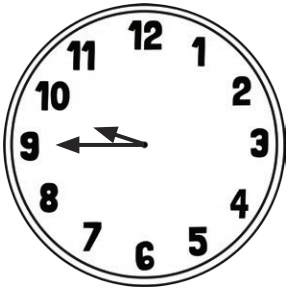

20 minutes before

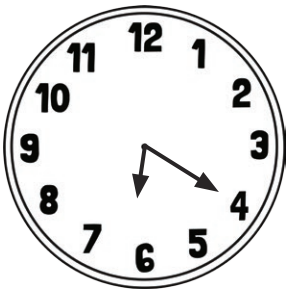

40 minutes after

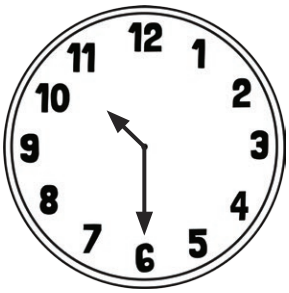

half an hour before

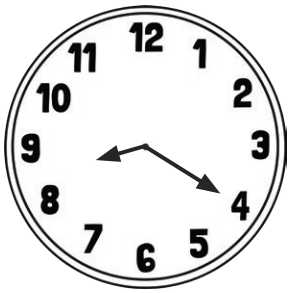

three quarters of an hour after

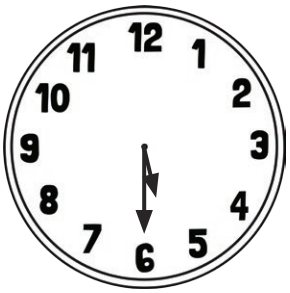

one hour and a half before

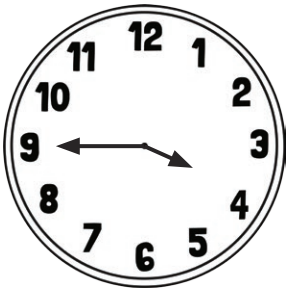

two and a half hours after

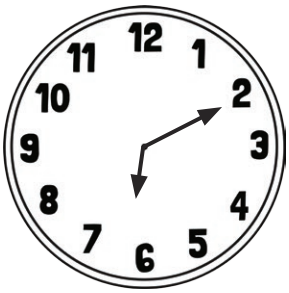

two hours, 40 minutes after

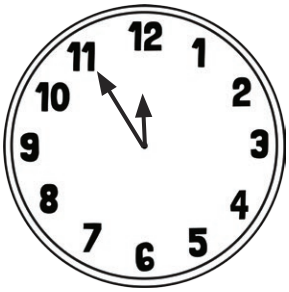

one hour fifty-five minutes before

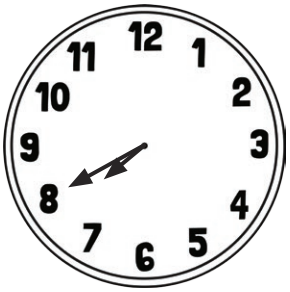

visit twinkl.com

Tell the Time: Drawing the Time

Draw the time...

1 hour before 4 o'clock

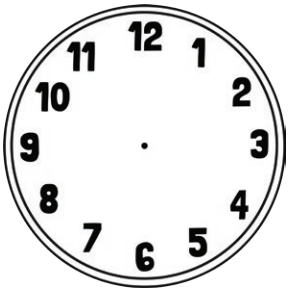

1 hour after half past 8

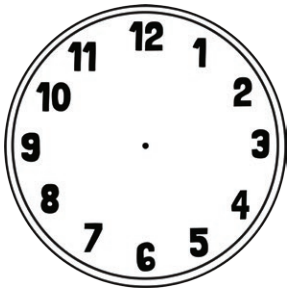

3 hours before quarter past 3

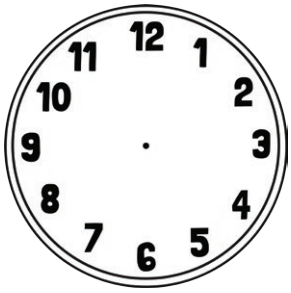

4 hours after quarter to 7

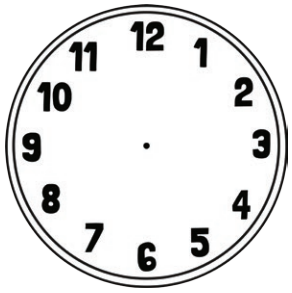

40 minutes before 5:40

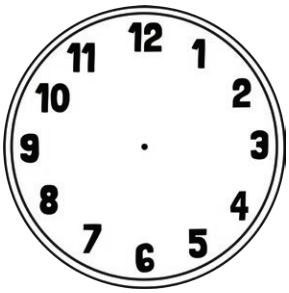

40 minutes after 2:05

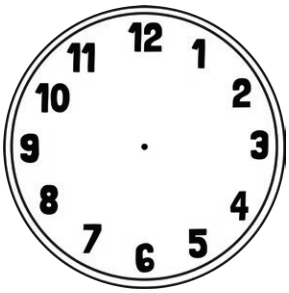

half an hour before 9:20

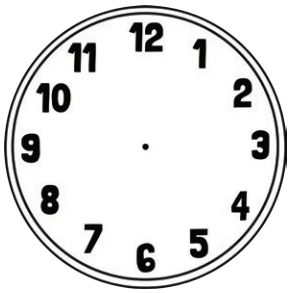

three quarters of an hour after 3:05

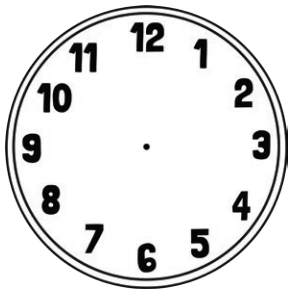

one hour and a half before 6:50

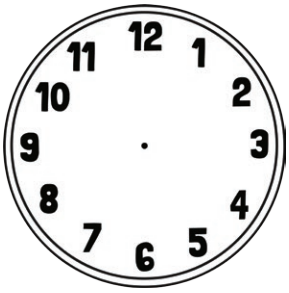

two and a half hours after 11:10

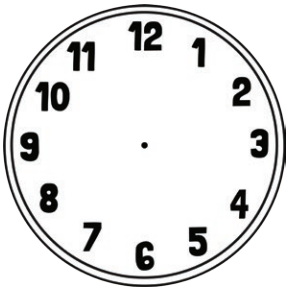

two hours, 40 minutes after 1:35

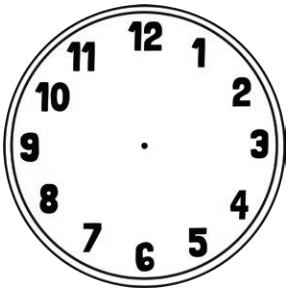

one hour fifty-five minutes before 3:25

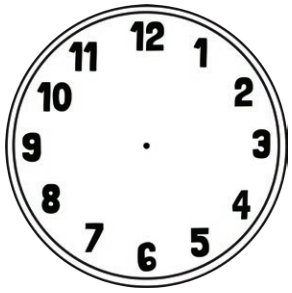

visit twinkl.com

Writing the Time **Answers**

Write the time...

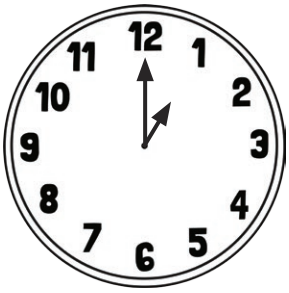

1 hour before

12 o'clock

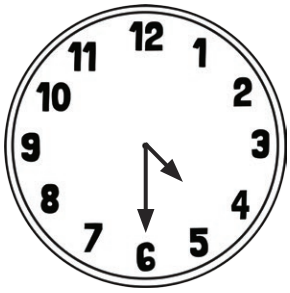

1 hour after

half past 5

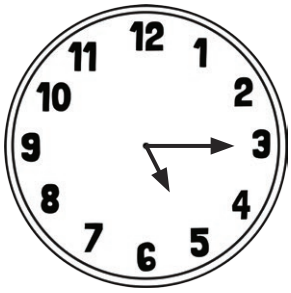

3 hours before

quarter past 2

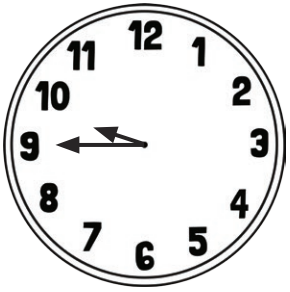

4 hours after

quarter to 2

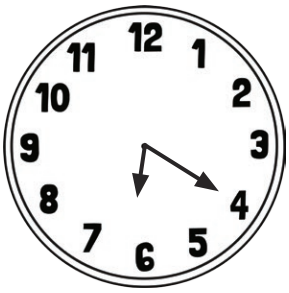

20 minutes before

6 o'clock

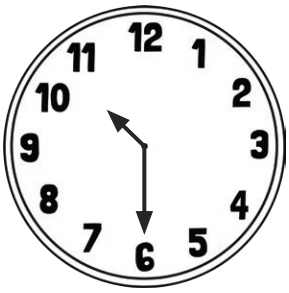

40 minutes after

11:10

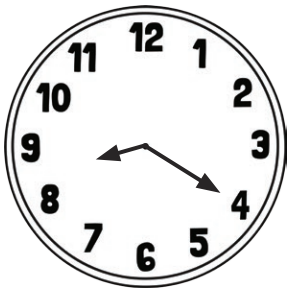

half an hour before

7:50

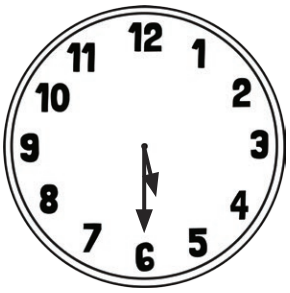

three quarters of an hour after

6:15

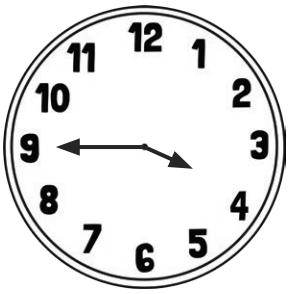

one hour and a half before

2:15

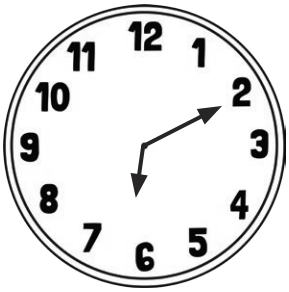

two and a half hours after

8:40

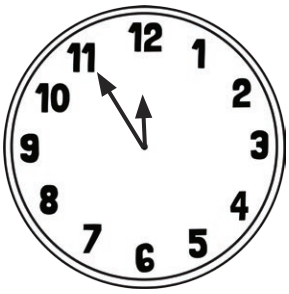

two hours, 40 minutes after

2:35

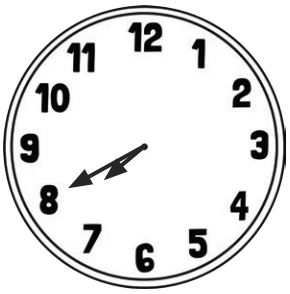

one hour fifty-five minutes before

5:45

Drawing the Time **Answers**

Draw the time...

1 hour before 4 o'clock

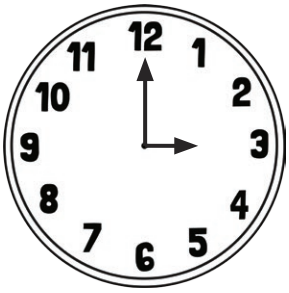

1 hour after half past 8

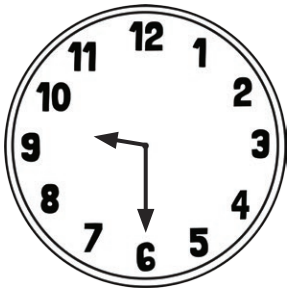

3 hours before quarter past 3

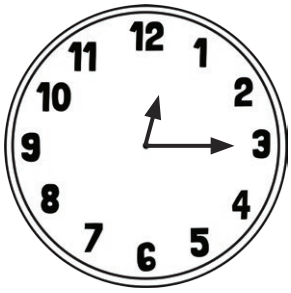

4 hours after quarter to 7

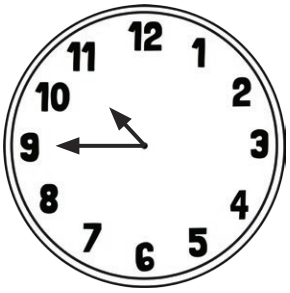

40 minutes before 5:40

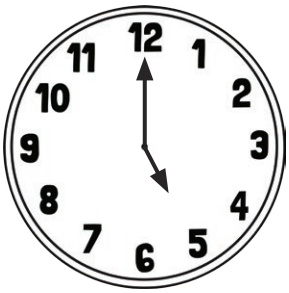

40 minutes after 2:05

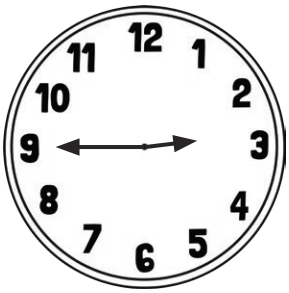

half an hour before 9:20

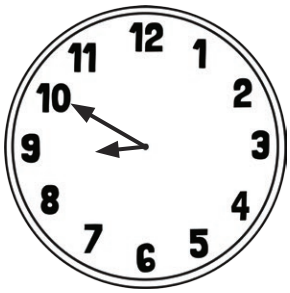

three quarters of an hour after 3:05

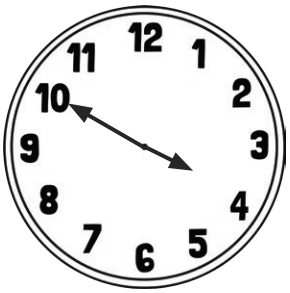

one hour and a half before 6:50

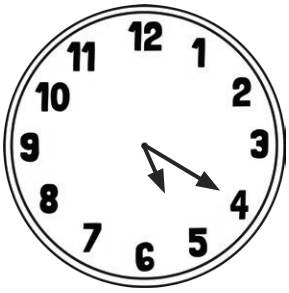

two and a half hours after 11:10

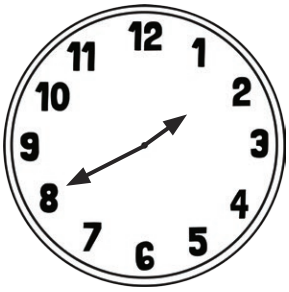

two hours, 40 minutes after 1:35

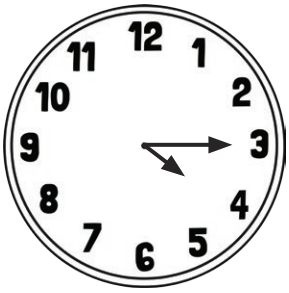

one hour fifty-five minutes before 3:25

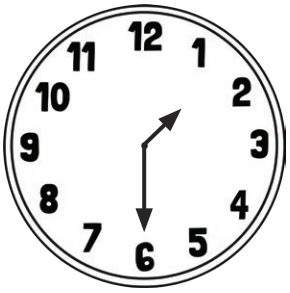